Name: _____

Centre : _____

Zone: _____

# NEW ZEALAND THEORY EXAM
# 13 June 2016
## Time allowed: 1½ hours

**INSTRUCTIONS TO CANDIDATES**

PLEASE READ THESE CAREFULLY BEFORE COMMENCING THE PAPER

1 Write your Name, Centre and Zone in the spaces at the top of this page.

2 Use only a blue or black pen. Cross out any work not to be marked. Any work in pencil or using Correction Fluid will NOT be marked.

3 Answer all questions in this printed exam booklet. If you have insufficient space for an answer, use any space on the back of the paper or you may use your own paper. Be sure to put your name on any extra sheets and label questions carefully. Make sure any extra sheets are handed in with your paper.

4 Teams referred to are BLACK and WHITE.

5 (a) It is NOT necessary to specify the infringer must stand beside and away from the player taking the penalty.
(b) Similarly, it is NOT necessary to specify the Umpire blows the whistle when penalising an infringement.

6 Check you have 30 questions in this exam booklet.

7 Read all questions carefully and answer only what is asked clearly and concisely.

8. For infringements where a general statement can cover a wide range of specific infringements, the specific statement must be used.

General: Incorrect playing of the ball
Specific: Tip, bat, catch

9 There are **60 marks available**. You must gain **51 marks (85%)** in order to pass.
**Mark allocations for each question are shown in brackets.**

| Total Mark | Result |
|---|---|
| | |

Marker Only

# TECHNICAL SPECIFICATIONS

This section of the exam tests your knowledge of the court, its related areas, the goal posts, the ball and the application of protocols around this section.

**Question 1:**

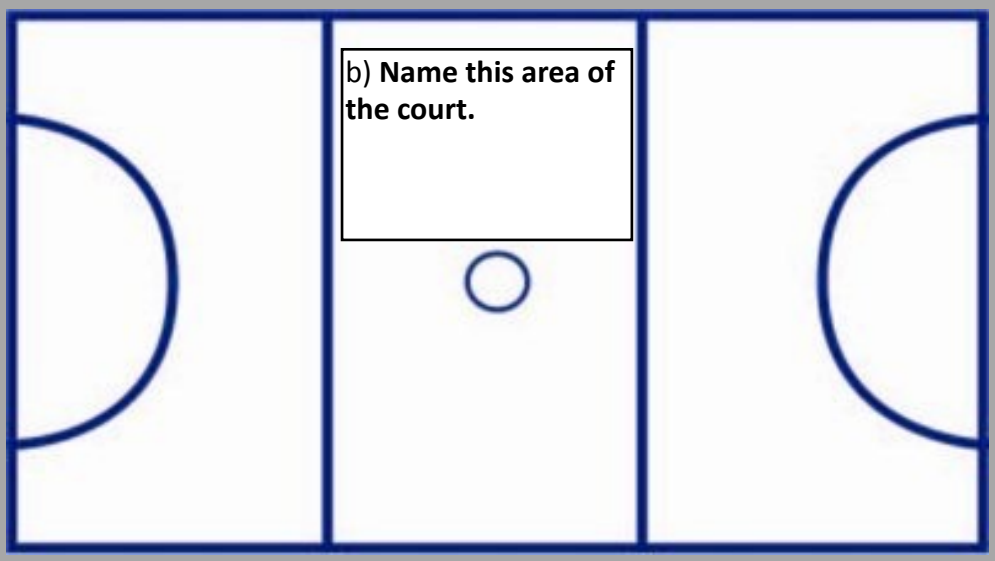

**Fill in the missing labels and measurements of court and related areas.**

| TEAM BENCH 1 | a) **Name this Bench** | UMPIRES' BENCH | TEAM BENCH 2 |
|---|---|---|---|

b) **Name this area of the court.**

d) **What is the measurement of this line?**

c) **What is the measurement of this line?**

MEDIA & STATISTICIANS ZONE

**(2 marks)**

**Question 2:**

**What are the technical specifications for the following :**

***(Circle your answer clearly)***

| | | | |
|---|---|---|---|
| **The vertical metal pole of the goalpost (in diameter)** | 65-100mm (2.5-4 inch) | 60-110mm (2-4.5inch) | 80-100mm (3.5-4 inch) |
| **A horizontal metal bar of length projecting from the front edge at the top of the pole, to which the ring is attached.** | 125mm (5 inch) | 150mm (6 inch) | 175mm (7 inch) |
| **The match ball measures (in circumference)** | 690 - 710mm (27 - 28 inch) | 600 - 710mm (26 - 28 inch) | 710 - 730mm (28 - 29 inch) |
| **The ball is inflated to a pressure of:** | 83 - 90 KPa (12 - 13 psi) | 76 - 83 KPa (11 - 12 psi) | 90 - 95 KPa (14 - 15 psi) |

**(2 marks)**

Marker Only

# MATCH DURATION, PERSONNEL AND PROCEDURES

This section of the exam tests your knowledge around the section match personnel and match procedures.

**Question 3:**

***A match consists of four quarters, each of 15 minute playing duration.***

**What is the length of the interval in the following game situations?**

*(Circle your answer clearly)*

| **Extra Time** *(Two halves of equal length…)* | Not exceeding 7 mins | Not exceeding 4 mins | Not exceeding 10 mins |
|---|---|---|---|
| **Half time during an hour game** | 10 mins | 12 or 8 mins | 5 mins |
| **Intervals during an hour game** | 2 mins | 5 mins | 4 mins |
| **Half Time during Extra Time** | 1 mins | 2 mins | 3 mins |

**(2 marks)**

**Question 4:**

***Using the words below to complete the following sentences.***

| | | | |
|---|---|---|---|
| team | officials | indicate | two |
| player | three | tell | umpires |

The first centre pass, during extra time, in each half is taken by the _____

entitled to the next centre pass. In the event of a tie remaining at the end of extra time, a

visual signal is placed at the _____ bench to _____ that

play will continue until one team leads by _____ goals.

**(2 marks)**

Marker Only

# SANCTIONS

This section of the exam tests your knowledge around the actions taken by an umpire against an infringing player, team official or bench player.

**Question 5: TRUE or FALSE**

**(Circle your answer clearly)**

| | | |
|---|---|---|
| **a)** A penalty pass is awarded for minor infringements? | **TRUE** | **FALSE** |
| **b)** The infringer must remain in the position indicated by the umpire and not move or take any part in play including verbal comments? | **TRUE** | **FALSE** |
| **c)** A player taking a free pass may shoot for goal? | **TRUE** | **FALSE** |
| **d)** The infringer must stand out of play and move quickly to the position indicated | **TRUE** | **FALSE** |

**(2 marks)**

**Question 6:**

**The umpire should refrain from blowing the whistle for an infringement when by so doing the non infringement team would be disadvantaged.**

State how an umpire indicates an advantage is being applied:

**1.** _____

_____

**2.**_____

_____

**(1 mark)**

Marker Only

# START OF PLAY

This section of the exam tests your knowledge of the rules at the start of the match.

**Question 7:**

***For the start of each quarter/ half:***

**List two of the three responsibilities players and teams are responsible for when play is due to start:**

**1.** _____

_____

**2.**_____

_____

**(1 mark)**

**Question 8:**

**At a centre pass, the centre must ensure s/he meets the correct conditions so that play can restart quickly.** *(Tick **ALL** below that show the correct position for the centre's foot position at a centre pass.)*

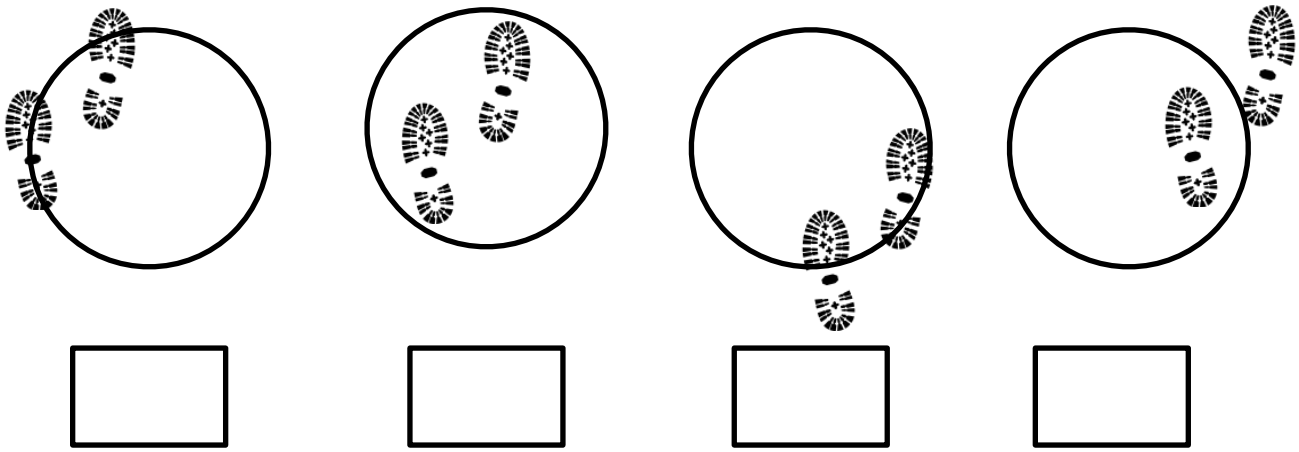

**(1 mark)**

**Question 9:**

***White's Centre Pass is untouched in the Centre Third and is caught by Black WA who lands astride the Transverse Line.*** *(What sanction and/or action would the Umpire take?)*

**a)** Free Pass White in Goal Third near where the ball crossed the Transverse Line

**b)** Let play continue

**c)** Free Pass White in Centre Third near where the ball crossed the Transverse Line

**d)** Let play continue, advantage rule applies

**(1 mark)**

Marker Only

# DURING PLAY

This section of the exam tests your knowledge of the rules during the match.

**Question 10:**
***Black WD arrives just after the whistle to start the game and quickly runs on Court to the vacant WD position.***

**Sanction/Action:**_____

_____

**Explain the reason for your action:** _____

_____

**(2 marks)**

**Question 11:**
**When the ball is ruled to be out of court and play restarts with a throw in, the player taking the the throw in must:**

**(Circle your answers clearly)**

| | | |
|---|---|---|
| **a)** Stand outside the court with at least one foot within 15 cm (6 in) of the line. | **True** | **False** |
| **c)** Ensure all other players are on the court before releasing the ball | **True** | **False** |
| **d)** Throw the ball at 3 seconds of taking up this position | **True** | **False** |
| **e)** May step behind any offside area while holding the ball | **True** | **False** |

**(2 marks)**

**Question 12:**
**White WA catches the ball just outside the Goal Circle. To gain balance, she leans on the ball inside the Goal Circle, before turning to pass the ball to the White GA.**

*What action would the Umpire take? (Circle the correct answer)*

a) Let play continue

b) Free Pass Black inside the Goal Circle where White C leaned on the ball.

c) Free Pass Black outside the White C leaned on the ball inside the goal circle.

d) Penalty Pass Black inside the Goal Circle where White C leaned on the ball.

**(1 mark)**

Marker Only

**Question 13:**
**White GS is shooting for goal and Black GK is defending correctly. At the end of three seconds, Black GK overbalances and places a hand on the ball.**

*What action would the Umpire take?* *(Circle the correct answer)*

a) Free Pass Black in the goal circle where White GS shot for goal

b) Penalty Pass White inside the Goal Circle where Black GK placed a hand on the ball

c) Let play continue

**(1 mark)**

**Question 14:**
**White WA catches the ball and rolls it to White C.**

**Infringement:**_____

**Sanction/ Action:**_____

_____

**(2 marks)**

**Question 15:**
**Black GA's shot at goal rebounds off the Goalpost. White GK bats the ball and it passes over and through the ring just before the Umpire blows the whistle to signal the end of the game.**

**Infringement:**_____

**Sanction/ Action:**_____

_____

**(2 marks)**

Marker Only

**Question 16:**

**White WD and Black GD catch the ball at the same time in the Centre Third. At the time the ball is caught White WD's right foot is partly outside the court.**

**Infringement:**_____

**Sanction/ Action:**_____

_____

**Explain the reason for your action:** _____

_____

_____

**(3 marks)**

**Question 17:**

**White WA jumps to receive a pass on the edge of the Goal Circle. Black WD moves into the landing space of White WA who falls and lands in the Goal Circle.**

**Infringement:**_____

**Sanction/ Action:**_____

_____

**Explain the reason for your action:** _____

_____

_____

**(3 marks)**

**Question 18:**

**Interference may occur in many different ways during a game of netball . List 3 ways that this may be observed.**

**1.** _____

_____

**2.** _____

_____

**3.** _____

_____

**(3 marks)**

Marker Only

**Question 19 :**

**White WA is taking a throw in along the goal third sideline. Black WD is defending from the correct distance with her hands over the ball. Before White WA releases the ball, she pushes the ball into Black WD's hands.**

**Infringement:**_____

**Sanction/ Action:**_____

_____

**Explain the reason for your action:** _____

_____

_____

**(3 marks)**

**Question 20: YES OR NO**

**(Circle your answers clearly)**

| | | |
|---|---|---|
| **a)** Is a suspended player able to join their team during an interval? | **Yes** | **No** |
| **b)** Is a player allowed to leave the court to defend their opponent? | **Yes** | **No** |
| **c)** Can the Captain clarify a rule during a blood stoppage? | **Yes** | **No** |
| **d)** Can an Umpire advance a penalty if a player disputes a decision? | **Yes** | **No** |
| **e)** Can a Team Official stand at their Team Bench during play? | **Yes** | **No** |
| **f)** Can a player who is within 0.9m (3ft) of an opponent without the ball stretch out their arms to intercept a ball? | **Yes** | **No** |
| **g)** When attacking, defending or playing the ball, opposing players may come into physical contact with each other? | **Yes** | **No** |
| **h)** Can a player throw the ball deliberately at another player? | **Yes** | **No** |

**(4 marks)**

Marker Only

**Question 21:**
**Black C is suspended for dangerous play.**

**a)** What must the Umpire advise Black C?

_____

_____

_____

**b)** What action must the Black team take to allow play continue?

_____

_____

**c)** After notifying the Umpire, when can Black C enter the Court at the end of the suspension period?

_____

_____

**(3 marks)**

**Question 22:**
**Black GS and White GK gain possession of the ball in quick succession. Black GS gains possession first.**

What are the umpire's actions for this phase of play?

**1.** _____

_____

**2.** _____

_____

**3.** _____

_____

**(3 marks)**

Marker Only

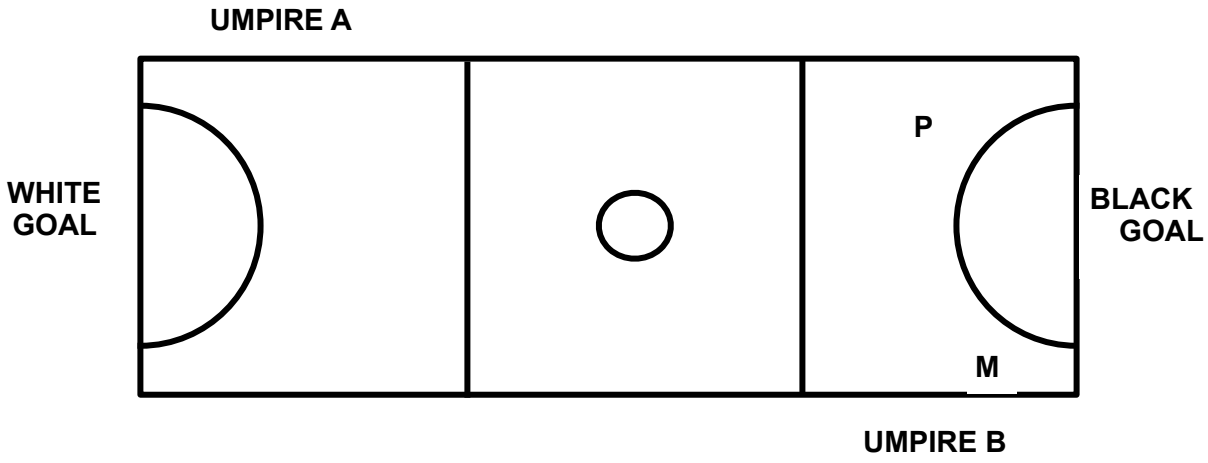

***Refer to the Court diagram below for Question 23:***

**<u>Question 23:</u>**

**a)** Black GS and White GK catches the ball simultaneously at Point P. Which Umpire takes this Toss Up?

_____

**b)** While the Toss is being taken, White C trips Black C at Point M. Which Umpire penalises this infringement?

_____

**(1 mark)**

Marker Only

# HAND SIGNALS

This section of the exam tests your knowledge of the hand signals used to support the decisions made while officiating the game of netball.

**24. Name these hand signals below:**

| | |
|---|---|
| 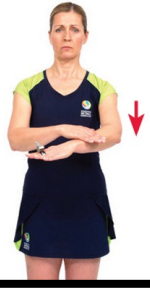 | 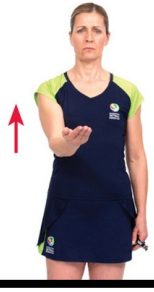 |
| **a)** | **b)** |
| 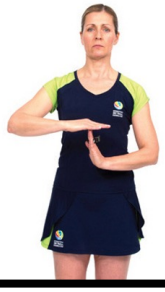 | 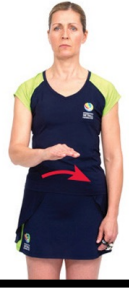 |
| **c)** | **d)** |
| 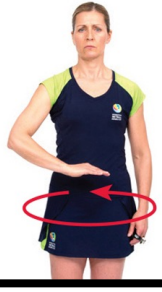 | 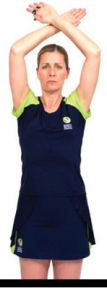 |
| **e)** | **f)** |
| 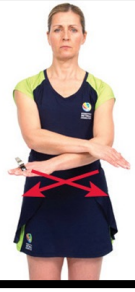 | 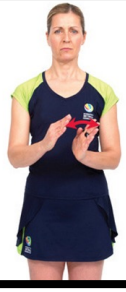 |
| **g)** | **h)** |

**(4 marks)**

Marker Only

# PROTOCOLS

This section of the exam tests your knowledge of the protocols relevant to the game of netball.

**Question 25:**
**Prior to the game the Captains toss for the choice of goal end or first Centre Pass.**
**Who must they notify of the result?**

_____ **and** _____

**(1 mark)**

**Question 26:**
**Who is responsible for each of the following?**

**a)** Providing hydration to the Match Umpires, if requested _____

**b)** Recording any suspensions which may occur _____

**c)** Advise the umpires if a player is too ill/injured to be moved _____

**d)** Indicating the direction of the Centre Pass _____

**(2 marks)**

**Question 27:**
**Describe the type of whistle an Umpire would use in the following situations:**

**a)** 10 second warning _____

**b)** 30 second warning _____

**c)** To instruct the time keeper to commence timing _____

**d)** During play for an infringement, toss up, out of court etc _____

**(2 marks)**

Marker Only

**Question 28:**
**Prior to the match the umpires check the players in their respective changing rooms/areas to ensure they meet all requirements.**

**(Circle your answers clearly)**

| | | |
|---|---|---|
| **(a)** It is recommended the umpires carry out the check of both teams together | **True** | **False** |
| **(**b) Umpires should be satisfied that hair is suitably tied back so as not to provide a hazard. | **True** | **False** |

**(1 mark)**

**Question 29:**
**Black WD is contesting for an intercept, during this attempt Black WD contacts White C. After this, a number of contacts occur in a short period of time and the umpire decides it is appropriate to issue a 'caution' for persistent infringing.**

*List the action/s that will be observed by the controlling umpire when cautioning a player.*

**1.** _____

_____

**2.** _____

_____

**3.** _____

_____

**(2 marks)**

**Question 30:**
**Complete the follow sentence.**

The umpire notices blood on leg of the Black GS and hold play. The player must leave the court

within _____ and may not return to the court until this has been

_____ or clothing replaced.

**(1 mark)**